Term 1 (22-23) Copy of Mid - Theory of Structures

1) نظرية الانشاءات) - CIV 111 - لطلبة الفرقة الاولى مدنى
1) نظرية الانشاءات)- CIV 201 - لطلبة المستويات

* Required

* This form will record your name, please fill your name.

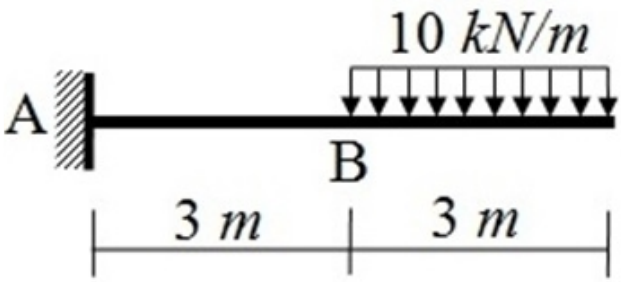

1

The vertical reaction at the fixed support is * (1 Point)

- 30 kN Upward

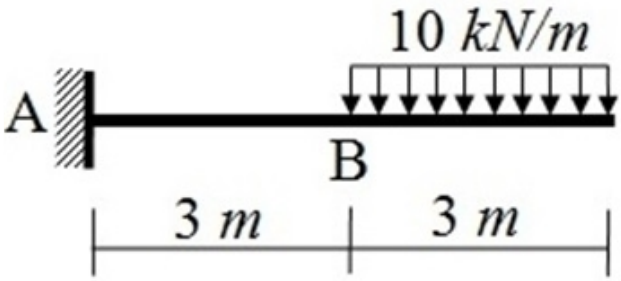

2

The moment reaction at the fixed support is * (1 Point)

- 135 kN.m Anticlockwise

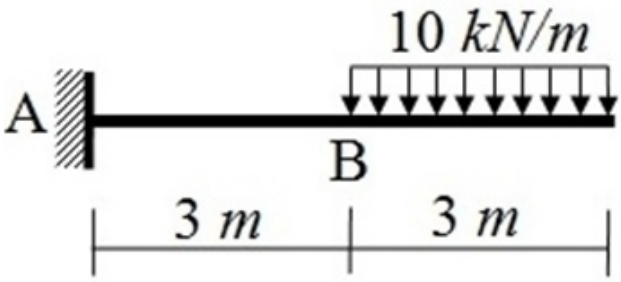

3

The normal force at B is *
(1 Point)

- Zero

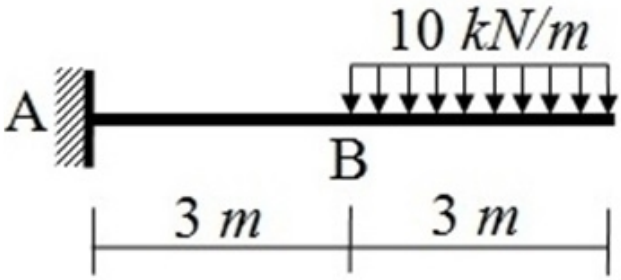

4

The shear force at A is *
(1 Point)

- 30 kN

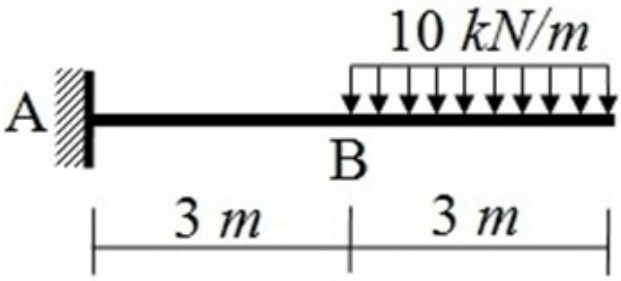

5

The shear force at B is *
(1 Point)

- 30 kN

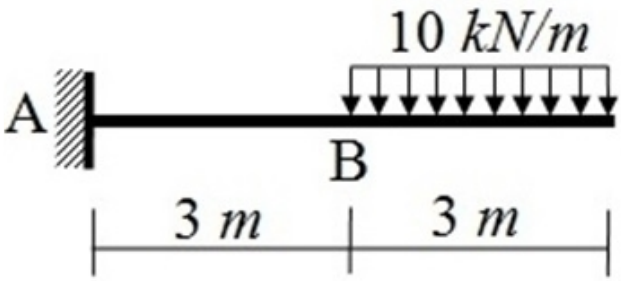

6

The bending moment at B is
* (1 Point)

- -45 kN.m

7

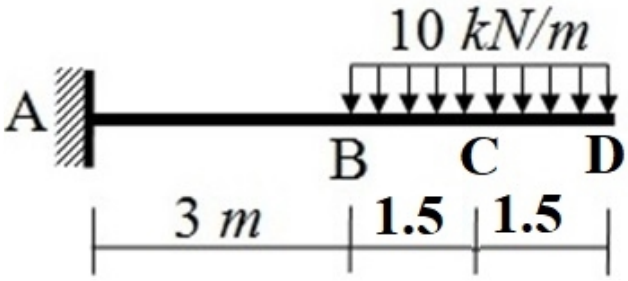

The shear force at C is *
(1 Point)

- 15 kN

8

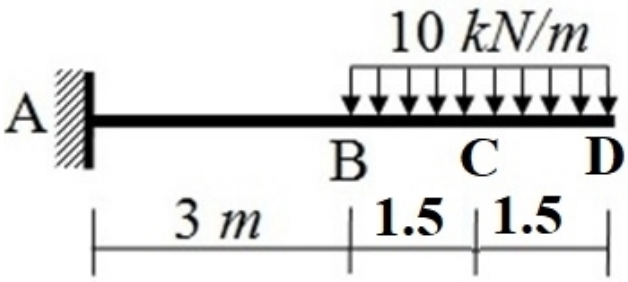

The shear force at D is *
(1 Point)

- Zero

9

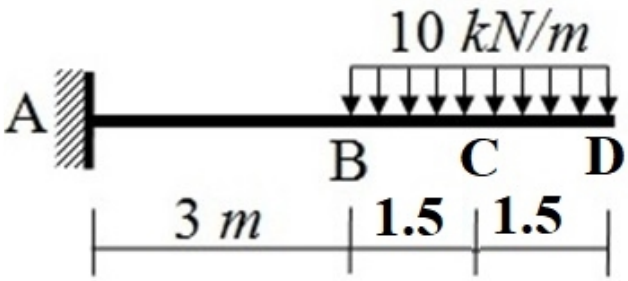

The bending moment at C is
* (1 Point)

- -11.25 kN.m

10

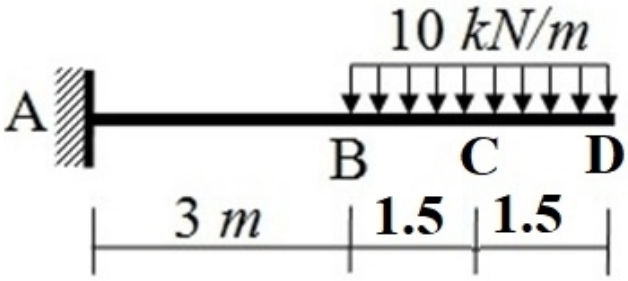

The bending moment at D is
* (1 Point)

- Zero

11

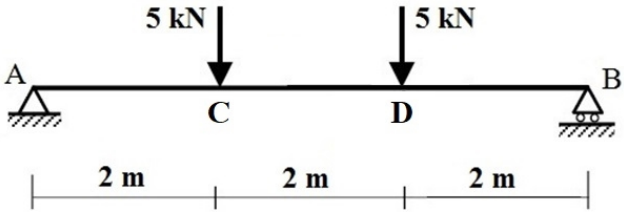

The horizontal reaction at the roller support is: *
(1 Point)

- There is no horizontal reaction at roller support

12

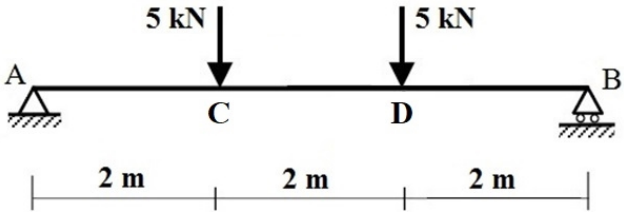

The vertical reaction at the hinged support is: *
(1 Point)

- 5 kN Upward

13

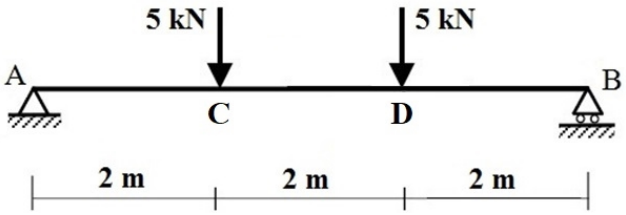

The normal force at D is: *
(1 Point)

- Zero

14

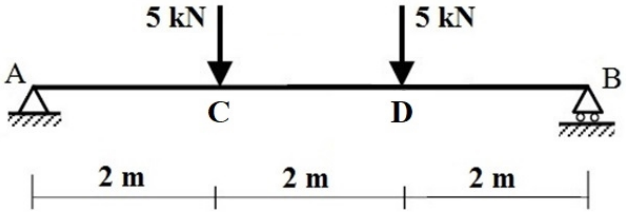

The shear force at A is: *
(1 Point)

- 5 kN

15

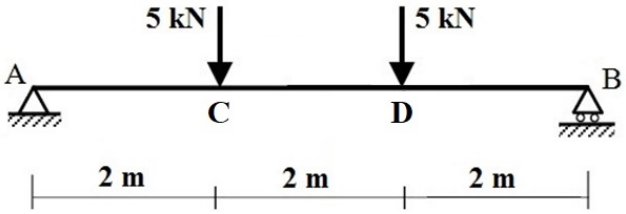

The bending moment at C is:
* (1 Point)

- 10 kN.m

16

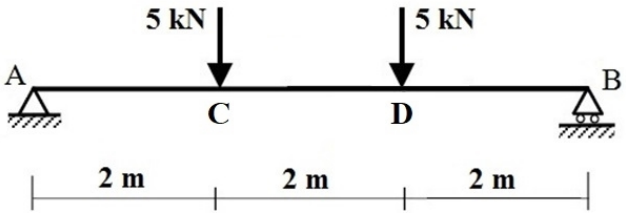

The bending moment at D is:
* (1 Point)

- 10 kN.m

17

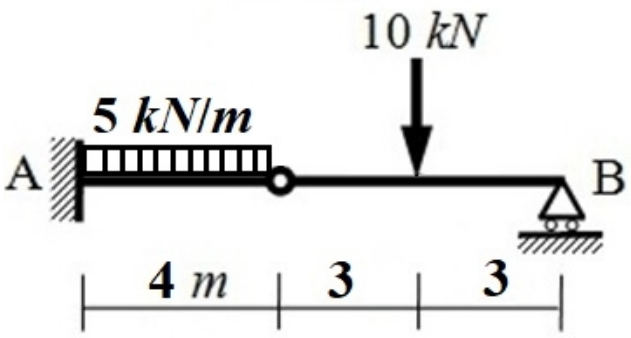

The vertical reaction at the roller support is: * (1 Point)

- 5 kN Upward

18

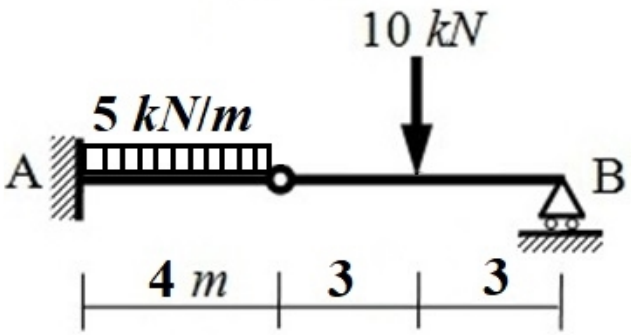

The vertical reaction at the fixed support is: * (1 Point)

- 25 kN Upward

19

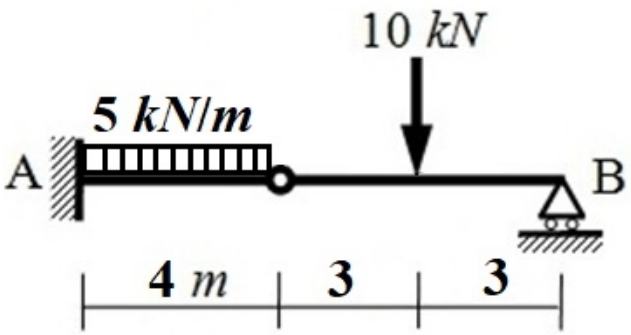

The shear force at A is: * (1 Point)

- 25 kN

20

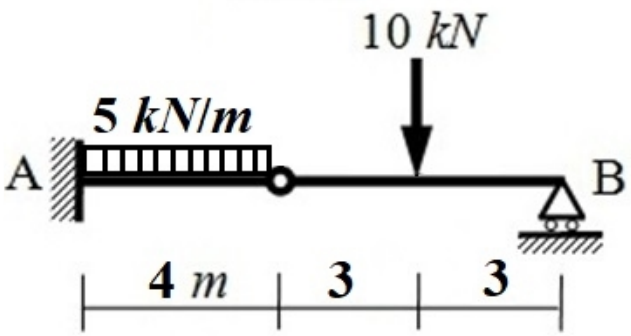

The shear force at B is: *
(1 Point)

- -5 kN

21

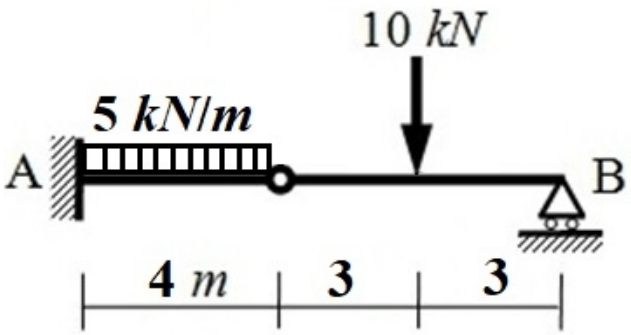

The moment reaction at the fixed support is: * (1 Point)

- 60 kN.m Anticlockwise

22

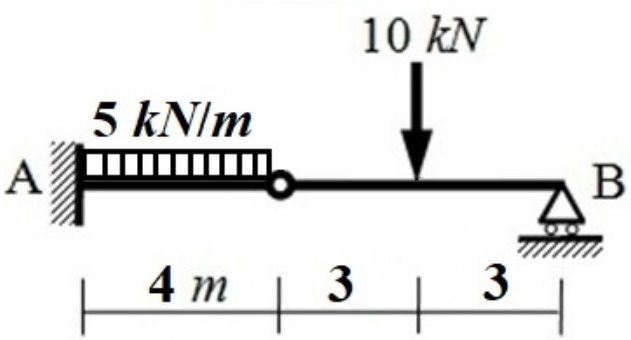

The bending moment at A is:
* (1 Point)

- -60 kN.m

23

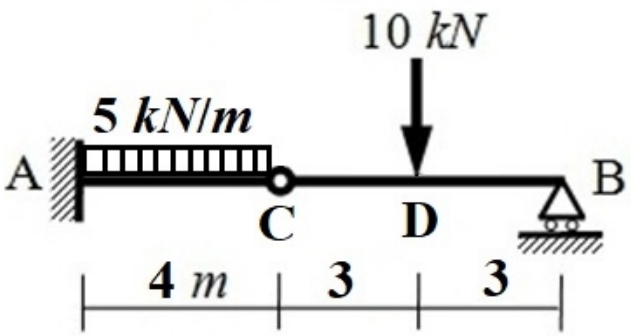

The shear force at C is: *
(1 Point)

- 5 kN

24

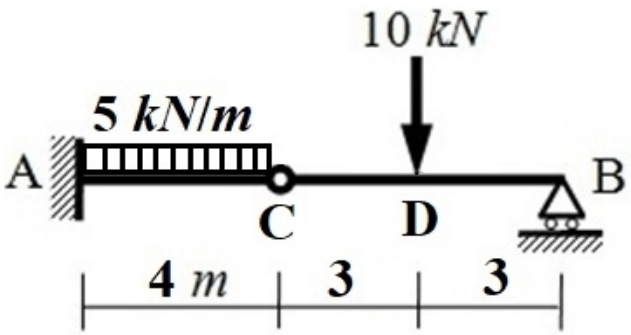

The shear force at just left of D is: * (1 Point)

- 5 kN

25

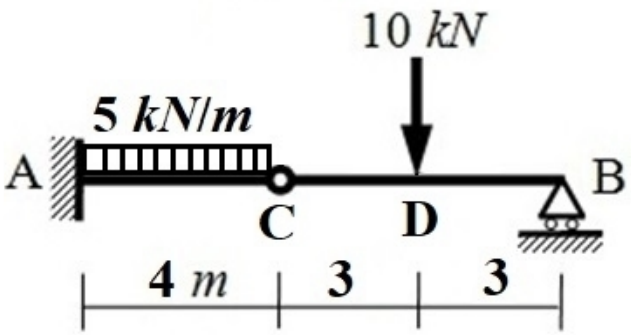

The bending moment at C is:
* (1 Point)

- Zero

26

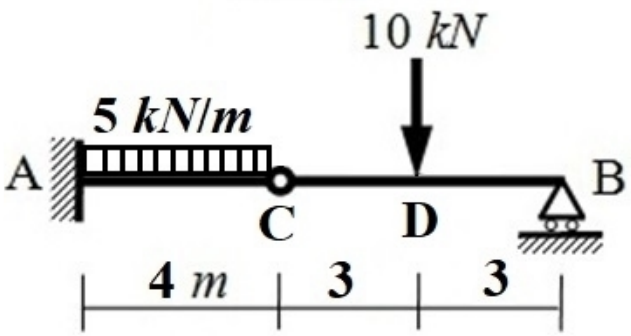

The shear force just at the left of D is: * (1 Point)

- 5 kN

27

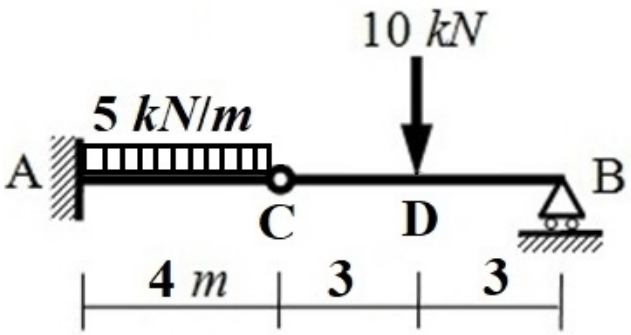

The shear force just at the right of D is: * (1 Point)

- -5 kN

28

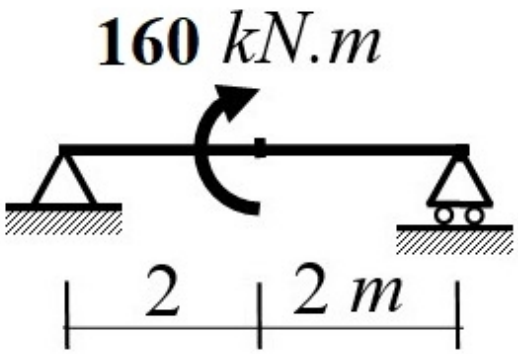

The vertical reaction at the hinged support is: * (1 Point)

- 40 kN Downward

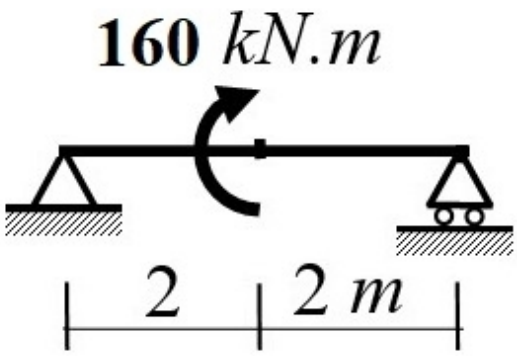

29

The shear force at the middle of the beam is: *
(1 Point)

- -40 kN

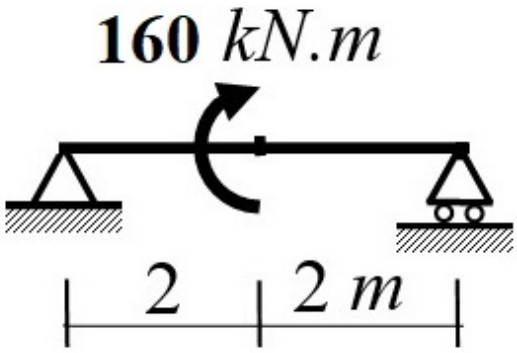

30

The vertical reaction at the roller support is: * (1 Point)

- 40 kN Upward

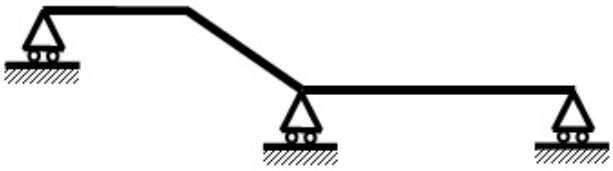

31

The shown structure is: *
(1 Point)

- Unstable

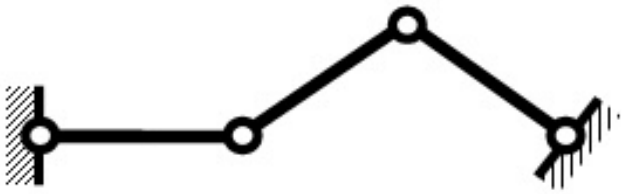

32

The shown structure is: *
(1 Point)

- Unstable

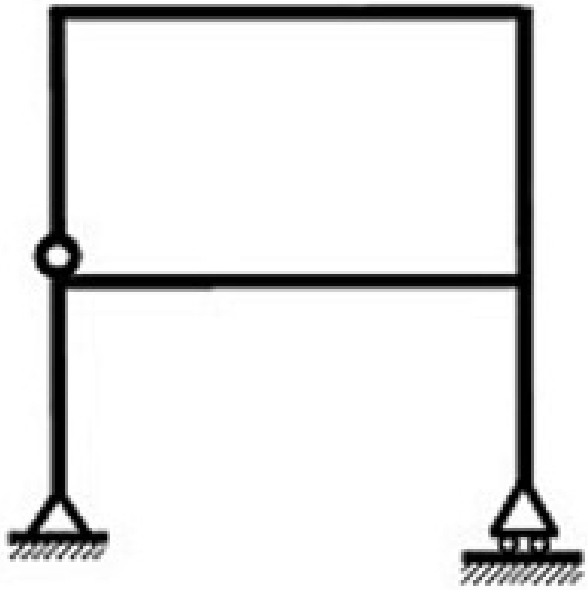

33

The shown structure is: *
(1 Point)

- Statically Indeterminate to the second degree

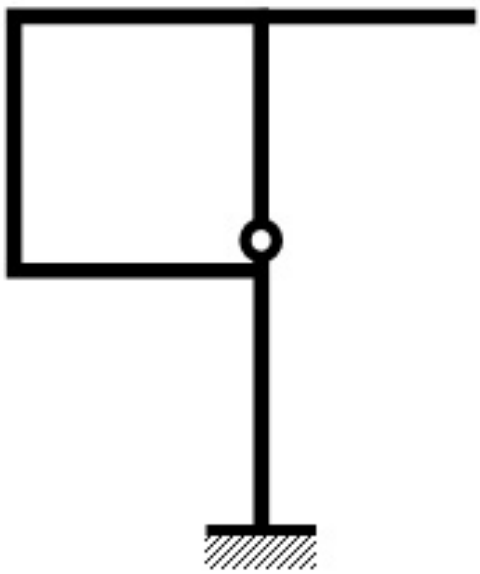

34

The shown structure is: * (1 Point)

- Statically Indeterminate to the second degree

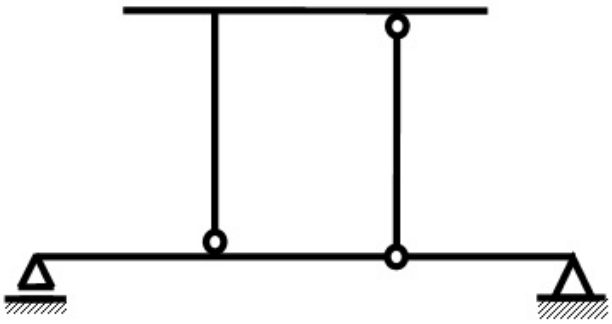

35

The shown structure is: *
(1 Point)

- Unstable

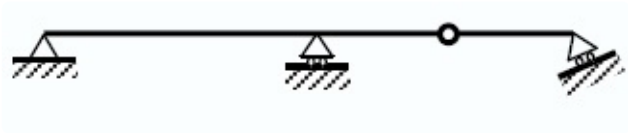

36

The shown structure is: *
(1 Point)

- Stable and Statically Determinate

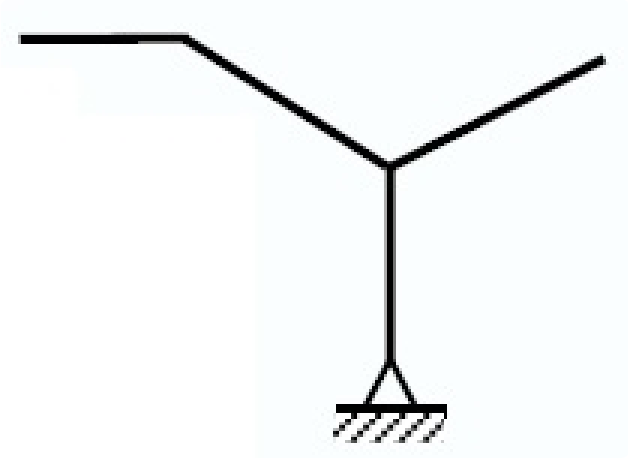

37

The shown structure is: *
(1 Point)

◯ Unstable

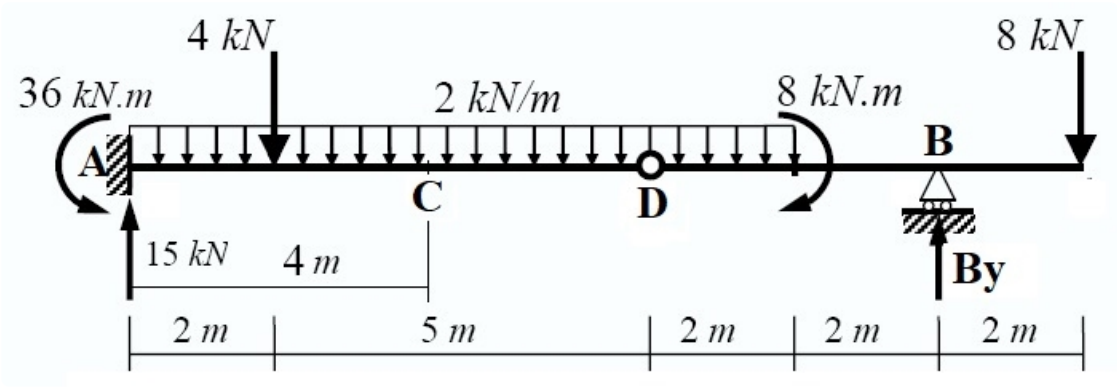

38

The shear force at C is: * (1 Point)

◯ 3 kN

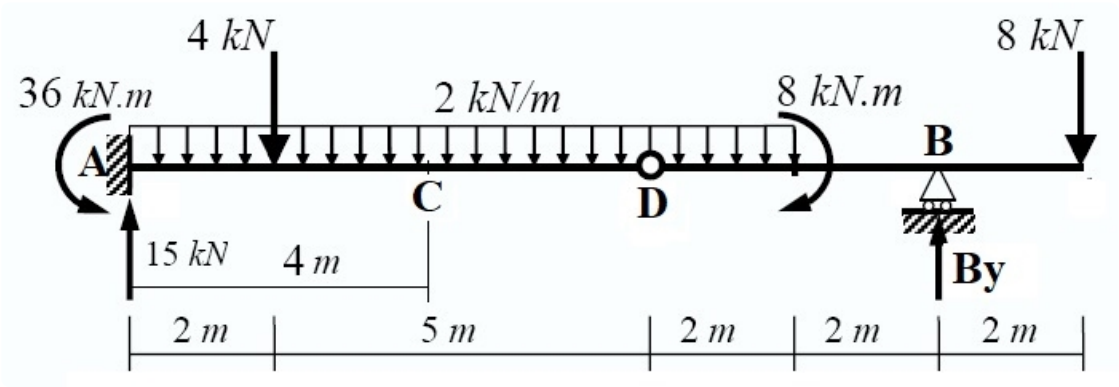

39

The bending moment at C is: * (1 Point)

- zero

40

اكتب اثبات الحضور * (1 Point)

41

(اكتب اسمك رباعى (مثال: محمد احمد محمود عبدالله *

42

* (اكتب كودك بالارقام (مثال: 20210008

This content is neither created nor endorsed by Microsoft. The data you submit will be sent to the form owner.

Microsoft Forms